Name_____

Use Pictures to Subtract

Skill 3

Learn the Math

You can find how many are left.

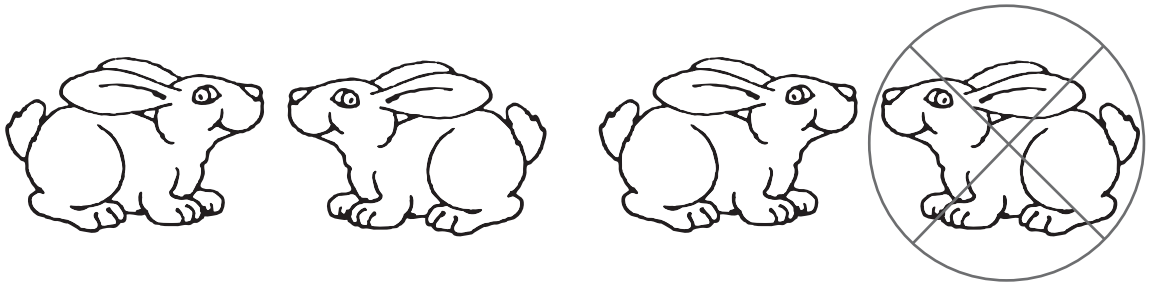

4 rabbits take away 1 rabbit

Count the rabbits that are left.

4 take away 1 is 3 .

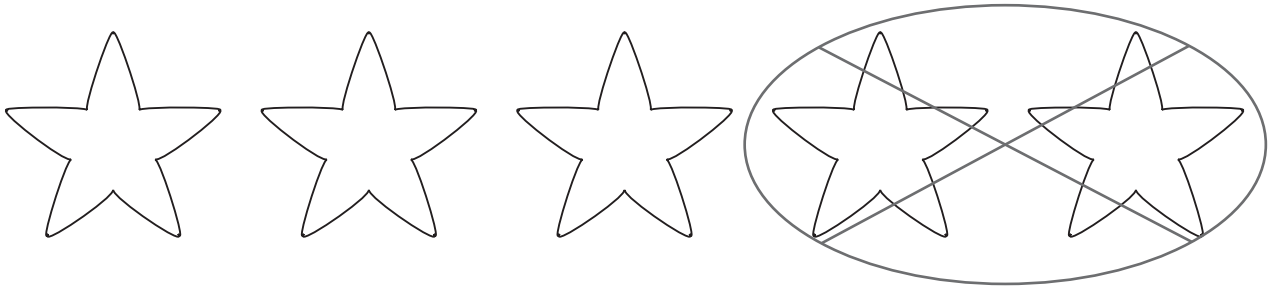

_____ stars take away _____ stars

Count the stars that are left.

5 take away 2 is _____ .

© Houghton Mifflin Harcourt

Write how many are left.

1.

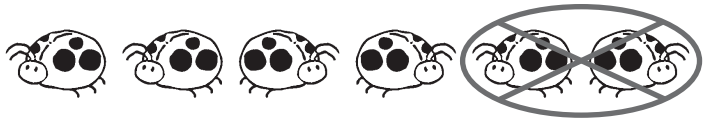

6 take away 2 is 4.

2.

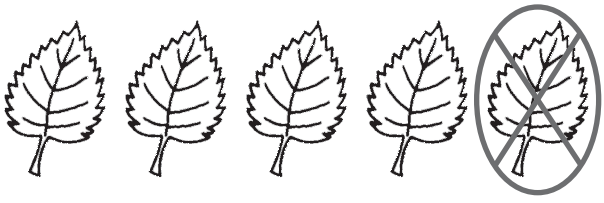

5 take away 1 is _____.

3.

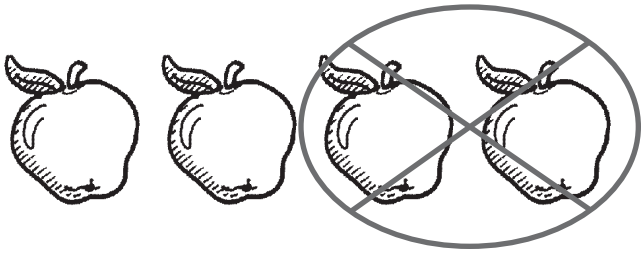

4 take away 2 is _____.

4.

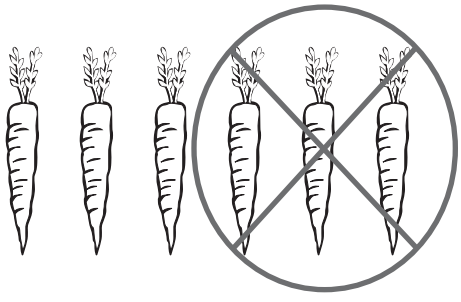

6 take away 3 is _____.

5.

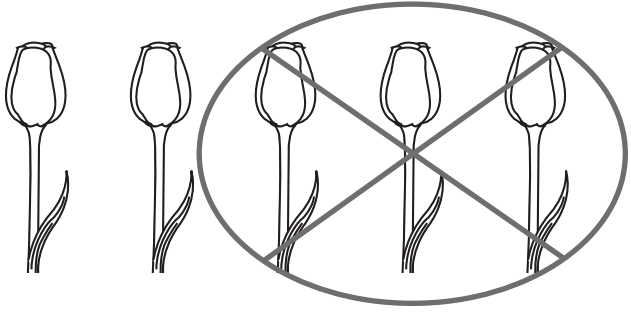

5 take away 3 is _____.

© Houghton Mifflin Harcourt