Name_____

Use Pictures to Add

Skill 1

Learn the Math

You can join groups to find how many there are in all.

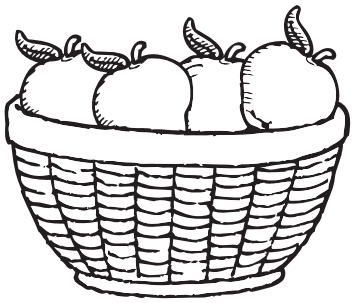

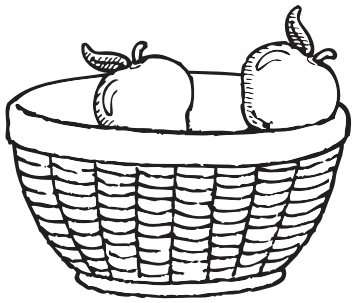

4 apples and 2 apples

Count all the apples. 4 and 2 is 6 .

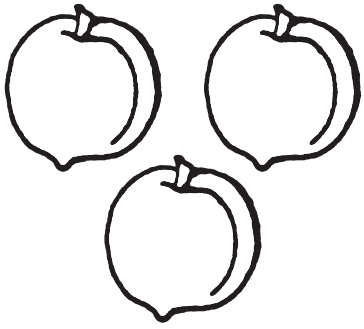

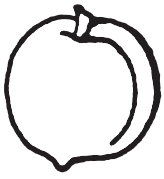

_____ peaches and _____ peach

Count all the peaches. 3 and 1 is _____ .

© Houghton Mifflin Harcourt

Write how many there are in all.

1.

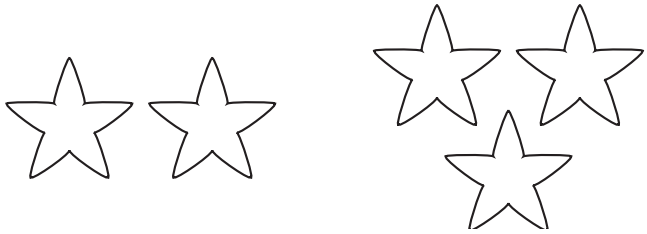

2 and 3 is 5.

2.

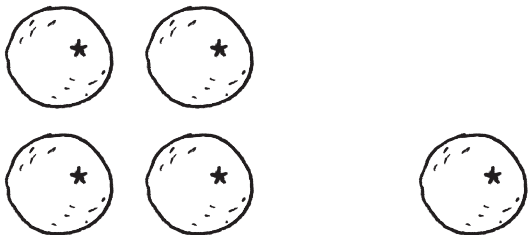

4 and 1 is _____.

3.

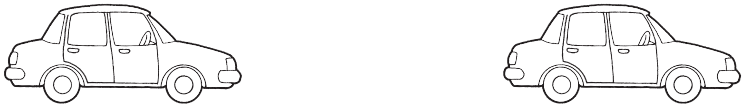

1 and 1 is _____.

4.

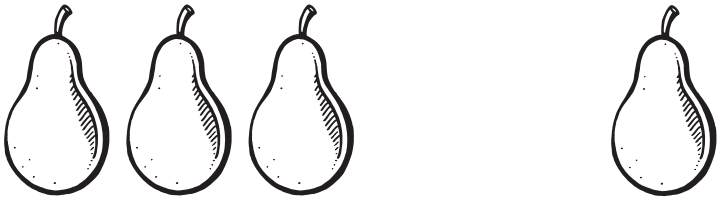

3 and 1 is _____.

5.

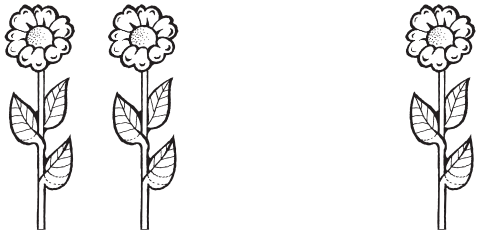

2 and 1 is _____.

© Houghton Mifflin Harcourt